KS2

Thursday 28th January 2021 – Year 3

9:00 – 10 am Close Reading	10 -11 am English	11-11.15	11.15-12.15 pm Maths	12.15 – 1.15 pm	1.15 -2:15 pm Art and Spanish
All reading learning will be linked to a book or text from Fiction Express or Active Learn. Our text this week is 'Tricks' by Cethan Leahy. We are reading Chapter 2 this week. https://en.fictionexpress.com/book/tricks/ 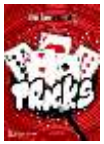 **LO: to use evidence from the text to justify my answers.** Start by reading Chapter 2 from 'Tricks' by Cethan Leahy. **Starter** spindly cowered morphed Include these words in your own sentences. In today's lesson we are going to use **APE** to help us answer questions. Remember: **A – answer it** **P - prove it** **E – explain it** **Modelled example** I have read an extract and used APE to help me answer the question. Have a look at my example	**LO: to generate ideas for my poem** We have looked at the poem,' The Magic Box,' by Kit Wright. Yesterday we thought of what we could put in the box/hat based on using our senses. Today we are going to use those ideas with given sentence starters. These are below for you to use. Here are my two examples for you to look at. The smell of hot, newly baked bread being taken out of the oven. The taste of ice, cold water sliding down my throat on a hot day Now complete the activity below.	*Break*	**M.L.O. to recall number bonds** Spend at least ten minutes on Top Marks Hit the Button – Number bonds. Go on up to 10, Up to 20 and Up to 100 and complete some of the activities to recall number bonds for 10, 20 and 100 https://www.topmarks.co.uk/maths-games/hit-the-button **L.O. to use column to subtract** Activity 1 Today we are going to recap using column to subtract Watch this video clip to remind ourselves https://www.youtube.com/watch?v=8JS397L9YfM Now you have a go at these – 63 – 25 = ____ 274 - 138 = ___ We are going to subtract amounts of money so we need to use place value very carefully and remember to always have the decimal point in the same place value column – watch video clip to remind you Now you try £8.36 - £1. 25 = £4. 73 - £2.39 = Explain you have a £5 note and want to work out how much	*Lunch*	**Art** LO: to plan and sketch cave paintings Today we are going to look at some examples of Cave Art What is Cave Art? Watch the video clips below to find out more https://www.youtube.com/watch?v=ZjejoT1gFOc https://www.youtube.com/watch?v=V6I1ZyJjqrs Twinkle PPT Write down five facts you have learnt about cave paintings Have a look at the examples below on the resources page. Sketch out some ideas for your 'Cave Painting'. You can sketch three or four designs and remember to use shading and hatching techniques, from last week

KS2

Thursday 28th January 2021 – Year 3

Activity Now it is your turn to answer some questions. **Remember to use APE.**			change you'll get from buying a monster. When we write an amount of money with two zeros using column we have borrow from the furthest digit that isn't a zero. Watch the video clip to remind ourselves https://www.youtube.com/watch?v=ML1KoW9JMwA Write £5·00 – £2·80 = , Make sure you write the money notation, £, and use column and place value to solve it **Activity 2:** **L.O. to use column to subtract** Choose three toys from the Monster Toy Shop and calculate how much change you will receive back if you pay for each one using a £5.00 note. Use column e.g. £5.00 - £2.80 **Challenge:** **L.O. to use column to subtract** Solve money word problems		**Spanish** Click on the Speekee links below Unit 17 – Who is it? https://www.speekee.com/blended-classroom/8159859a824311ba33ba69124bb84d243cc9a334 Unit 18 – What's in the bag? https://www.speekee.com/blended-classroom/dc1fb83fa71198d71270bffe9c87c57b927cf88f Write down the new Spanish vocabulary you have learnt during this unit **Super Learning!** To finish this afternoon's learning please choose a book to either read in silence or to an adult for at least 10 minutes. Remember to discuss the book with someone in your family.

Please send your completed work to 3A@marshill.bham.sch.uk / 3W@marshill.bham.sch.uk
English and Maths to be emailed by 12.30pm Foundation work to be emailed by 2.30pm. This is to allow staff to respond to work completed daily

KS2

Thursday 28th January 2021 – Year 3

Close Reading

Modelled example

Question:

How do you think Colin felt when he told Grimdok who he was?

Answer the question by using APE like this.

A	I think Colin was very nervous telling him.
P	I know he was nervous because he gulped as he told Grimdok that he was only a kid.
E	Colin gulped. “Oh, I’m only a kid.”

KS2

Thursday 28th January 2021 – Year 3

Now you have a go:

Question 1

On page 2 why did the villagers stop cheering?

A	
P	
E	

KS2

Thursday 28th January 2021 – Year 3

Question 2

On page 3 whilst Colin, Logan and the villagers were frightened of Grimdok's magic, how do we know that Grimdok himself was not frightened?

A	
P	
E	

KS2

Thursday 28th January 2021 – Year 3

English

Use these sentence openers to write your own ideas in the style of 'The Magic box'

The smell of_____

_____

_____

The taste of _____

_____

_____

The feel/touch of _____

_____

_____

The thought of _____

_____

_____

KS2

Thursday 28th January 2021 – Year 3

The memory of _____

_____

_____

The sound of _____

_____

_____

The colour of _____

_____

_____

The sight of _____

_____

_____

KS2
Thursday 28th January 2021 – Year 3

Maths

Activity 2

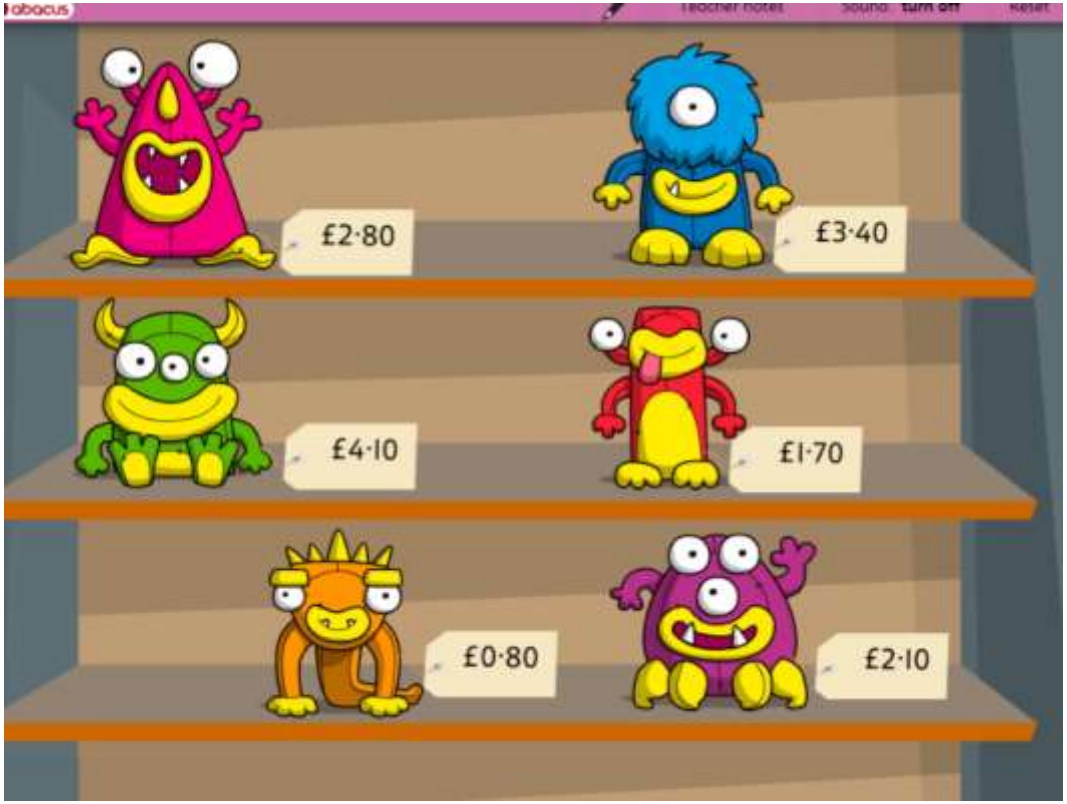

You can choose which toy you buy from the shop and then imagine you are paying with a £5 note so e.g. your calculation would be

£5.00
\- £4.10

Remember your decimal points must be in the same place value column or they will get angry and make you get the wrong answer

KS2

Thursday 28th January 2021 – Year 3

Challenge

Lewis went to the shop and bought a magazine for £3.80,
He paid for them with a £5.00 note
How much change did the shopkeeper give him back?

Mia just loves swimming, and she bought some new goggles at £7.40.
She paid for them with a £10.00 note
How much change did she receive back?

KS2

Thursday 28th January 2021 – Year 3

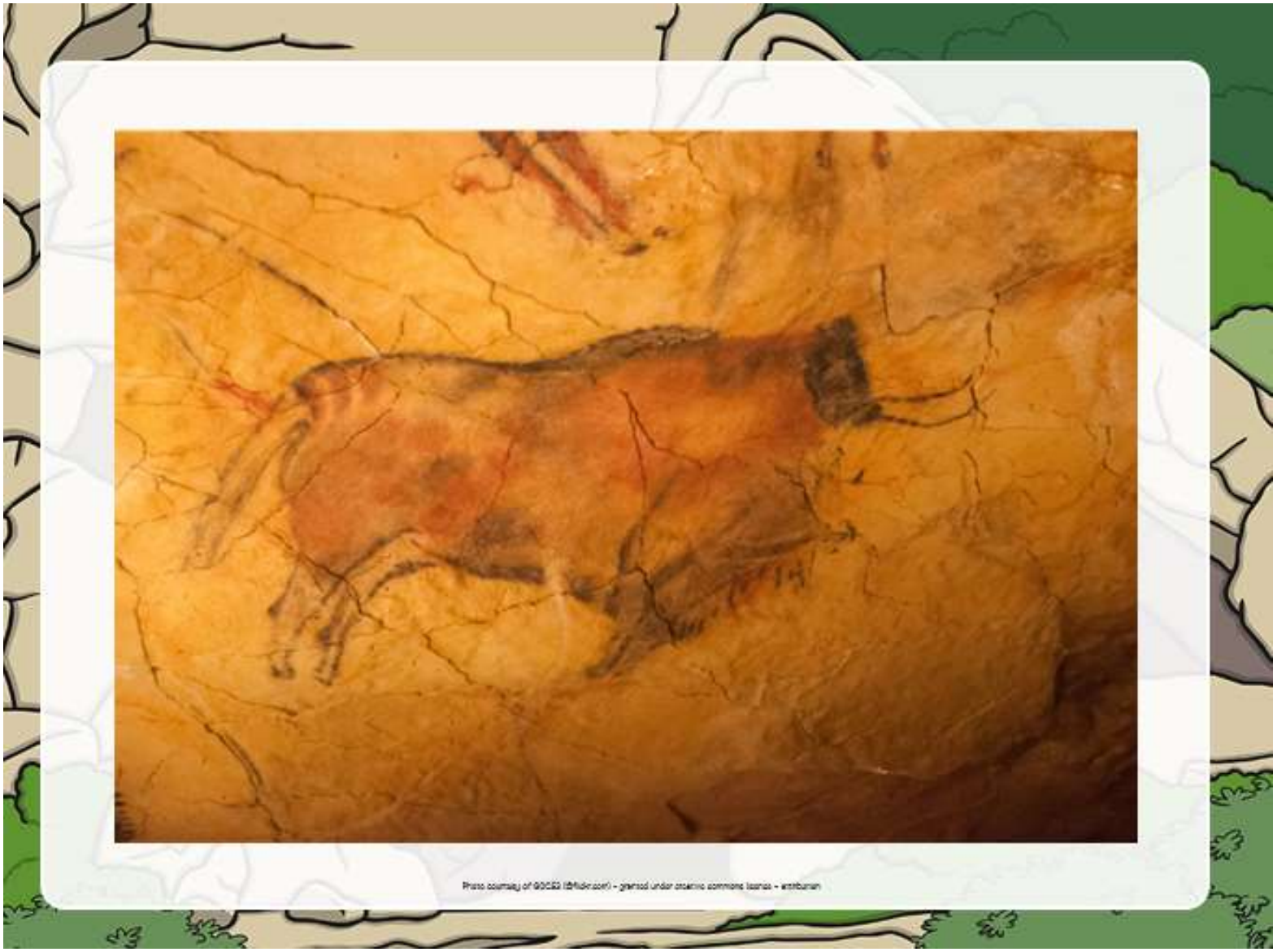

Art

KS2

Thursday 28th January 2021 – Year 3

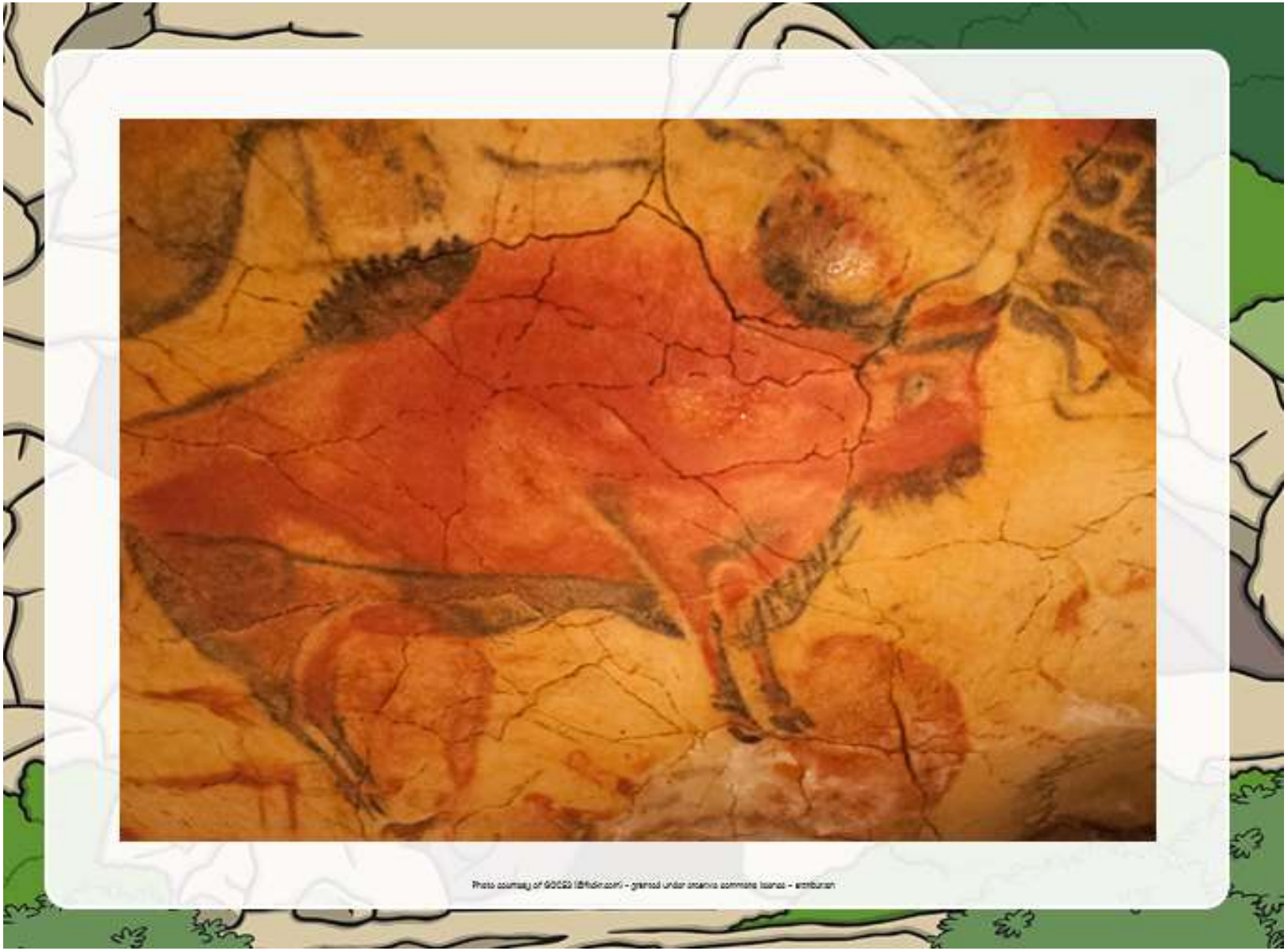

KS2

Thursday 28th January 2021 – Year 3

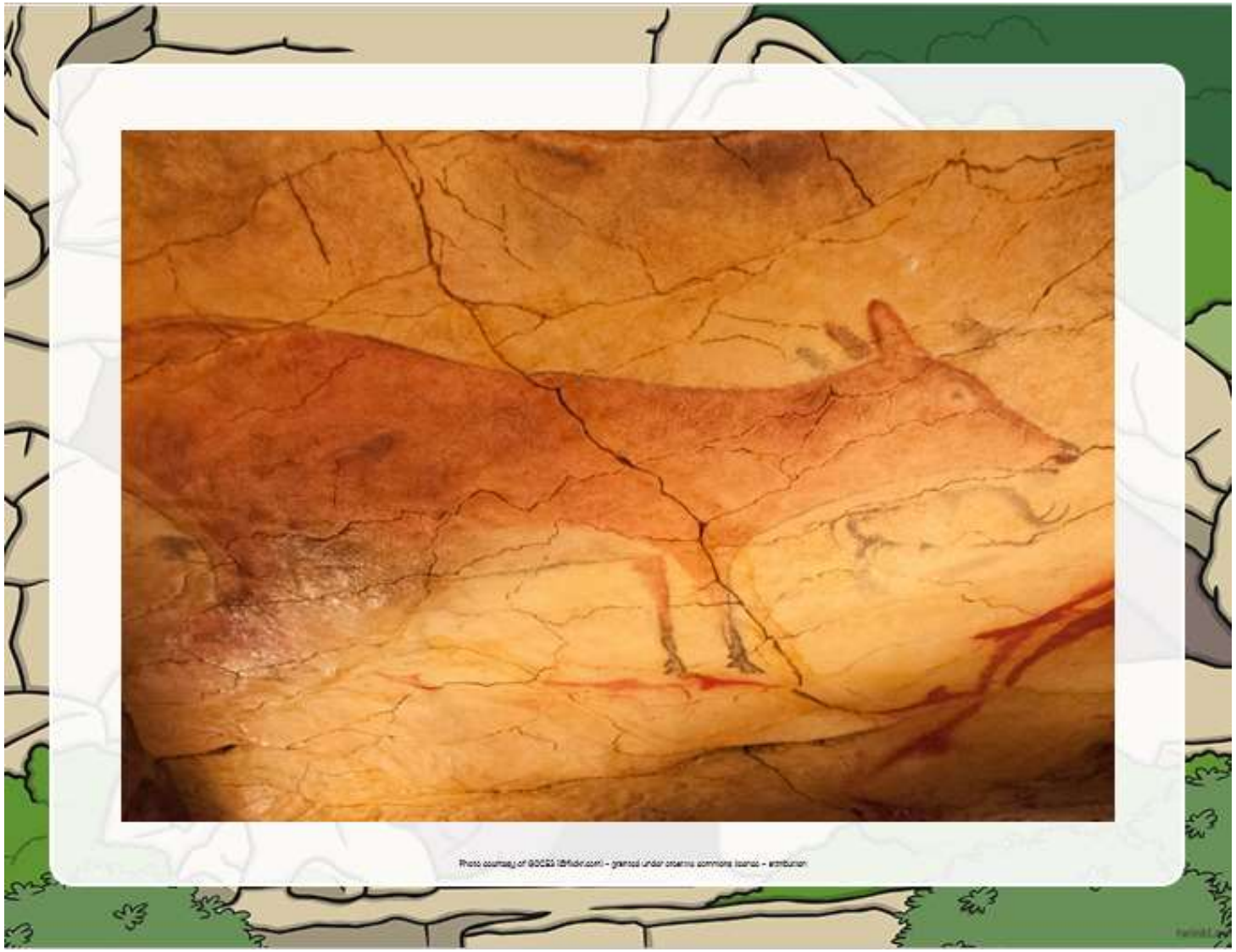

KS2

Thursday 28th January 2021 – Year 3

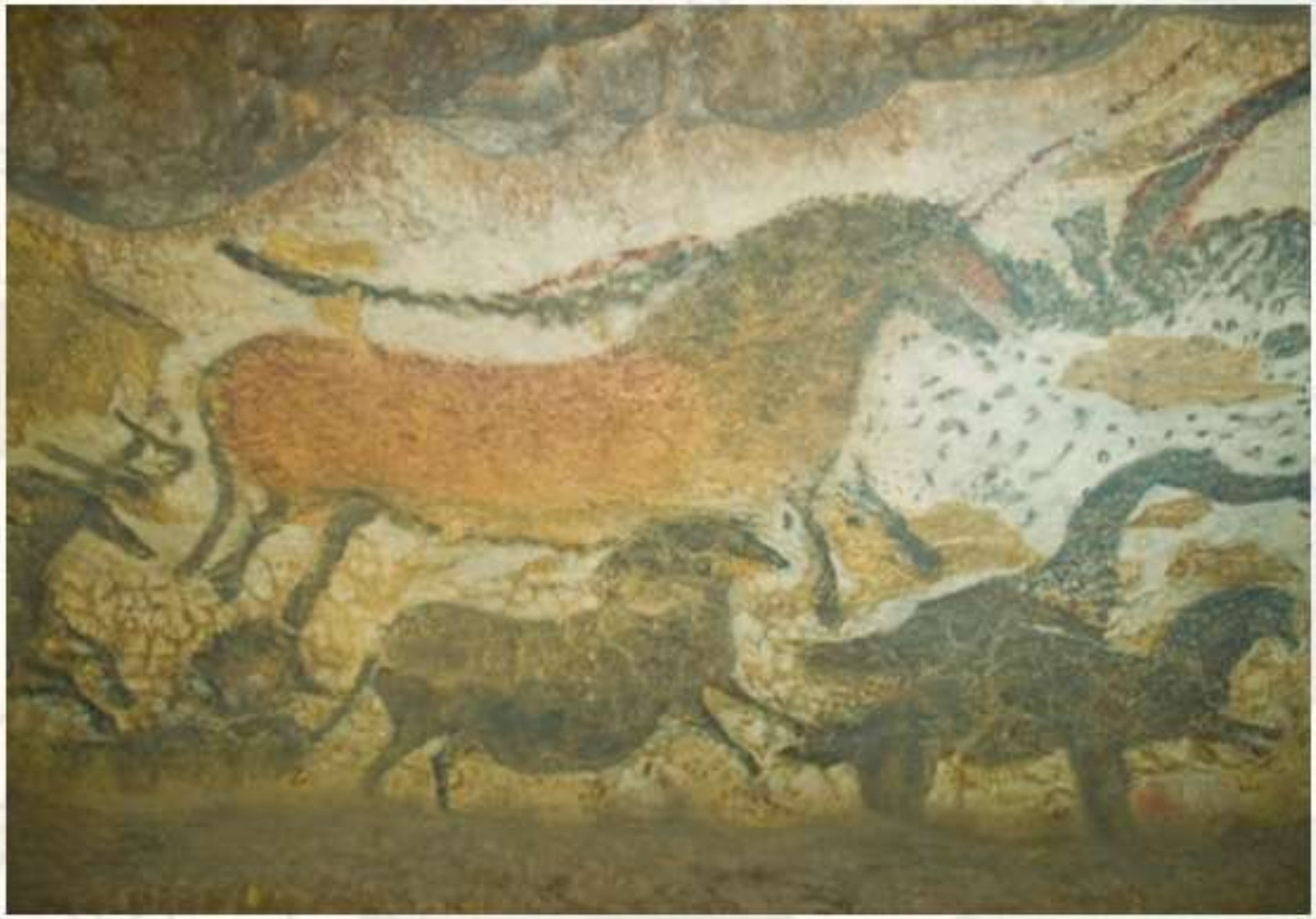

Photo courtesy of Jack Vontobel (flickr.com) - general under creative commons license - attribution